Preštej število »smeškov« v prvem stolpcu in enako število nariši v zadnjem.

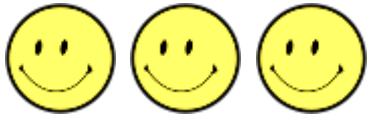	3	
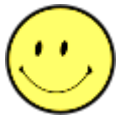	1	
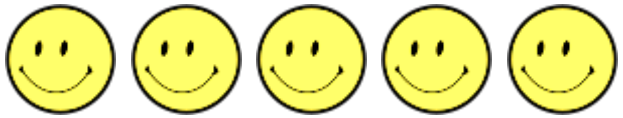	5	
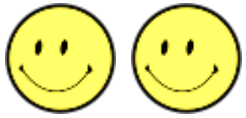	2	
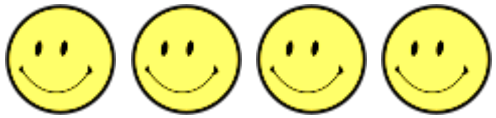	4	